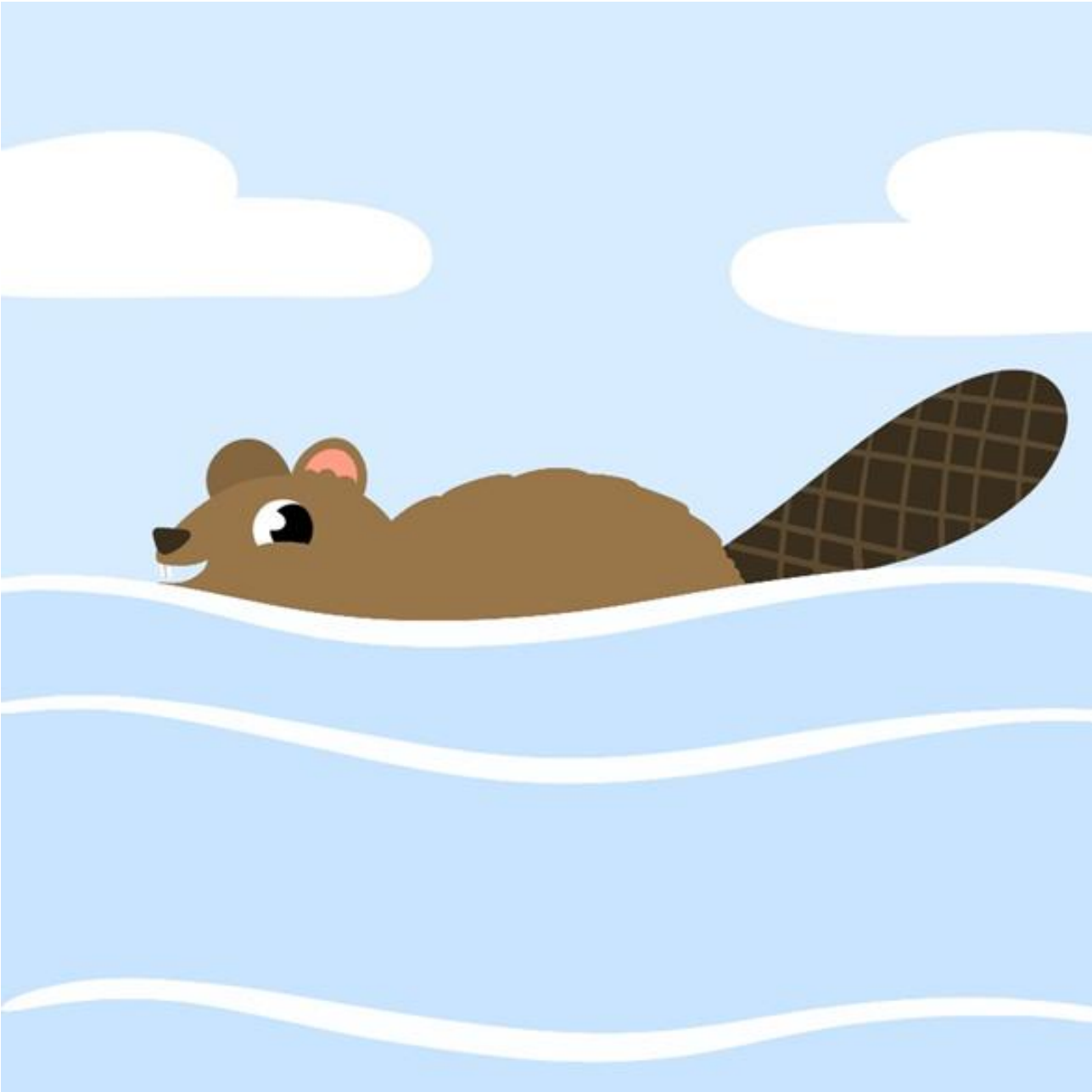

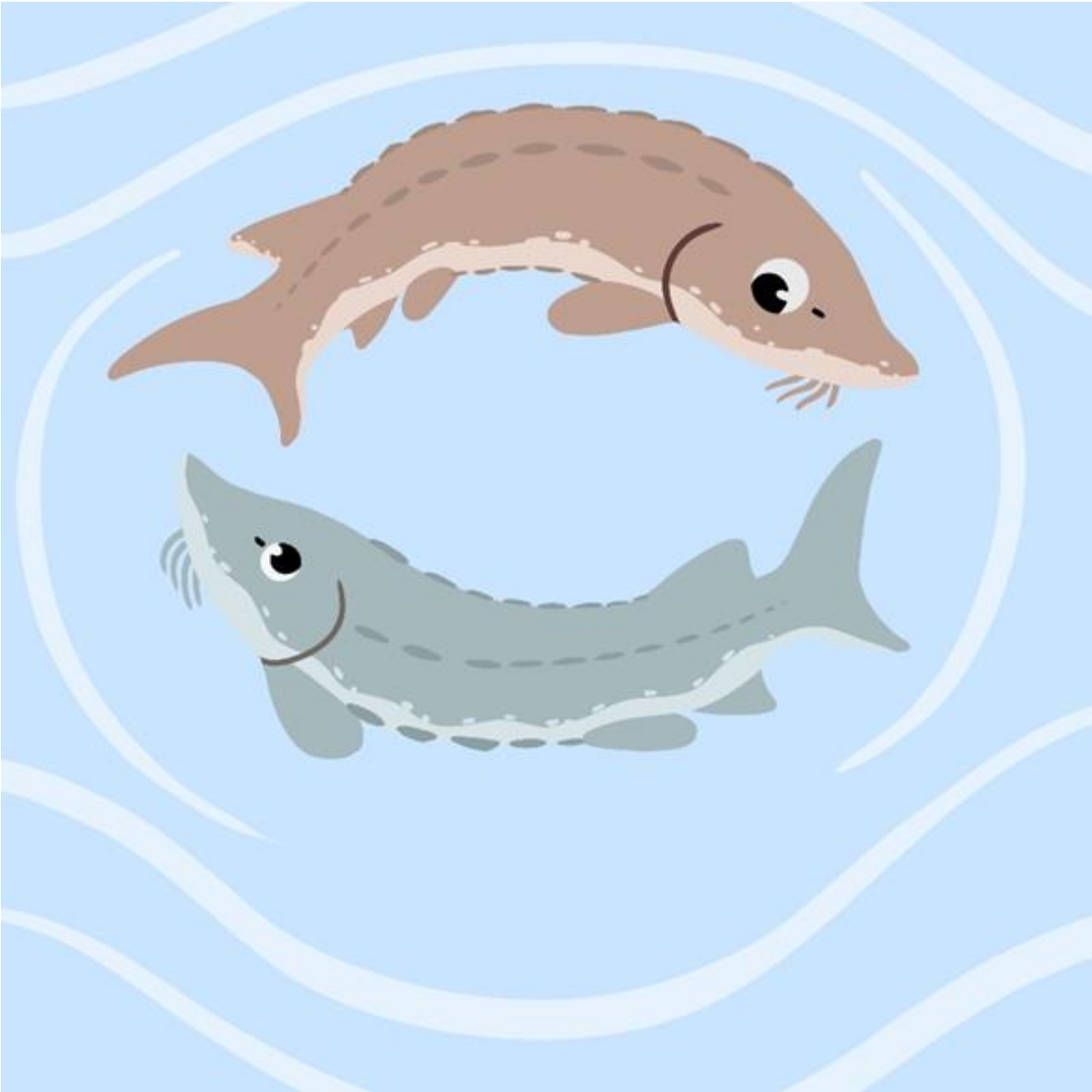

1

Aaniin minik amikwag?

How many beavers?

Agindaasodaa!

Let’s count!

Bezhig

One

Bezhig Amik

One beaver

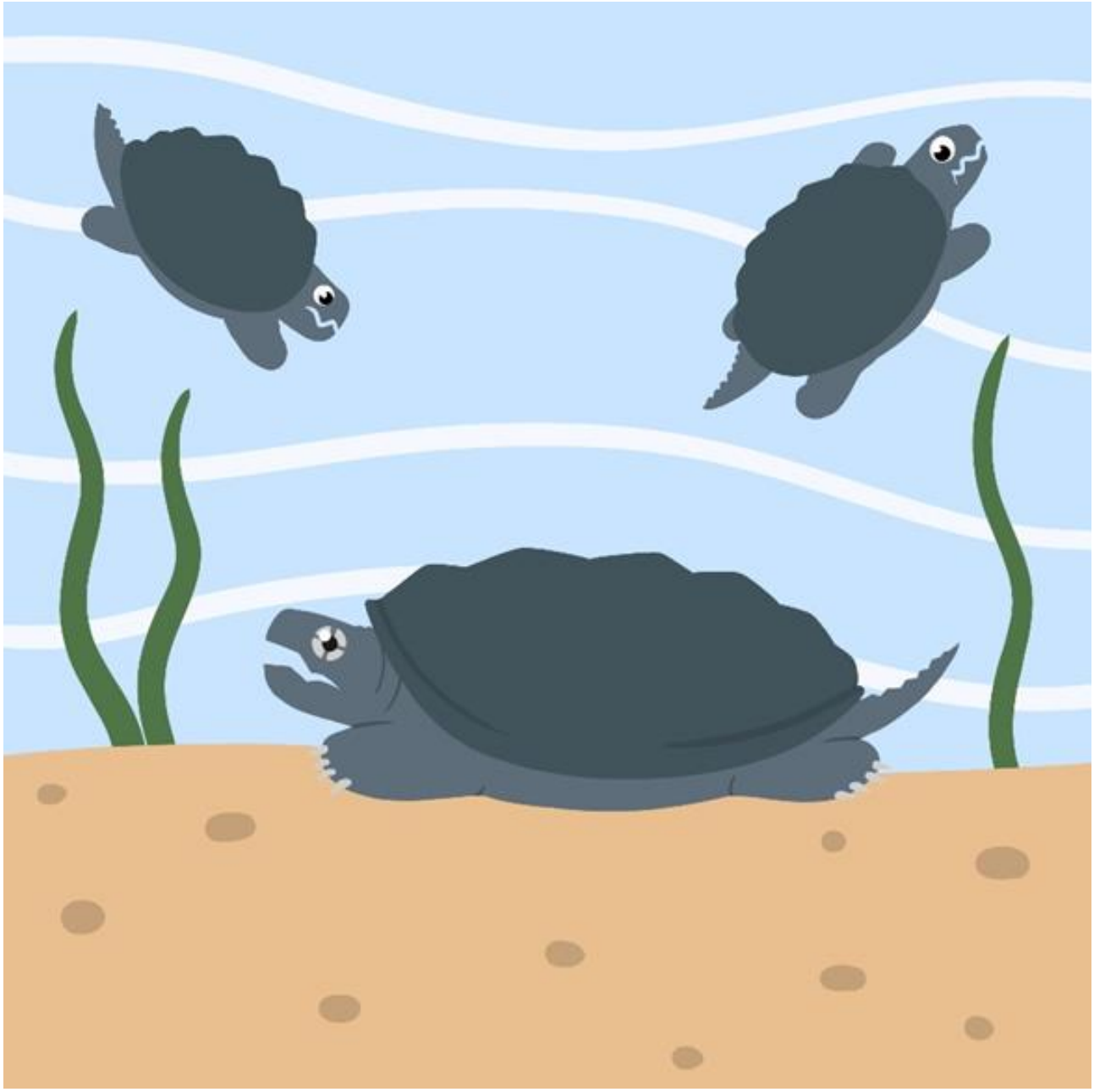

2

Aaniin minik namewag?

How many sturgeon?

Agindaasodaa!

Let's count!

Niizh

Two

Bezhig name, niizh namewag

One sturgeon, two sturgeon

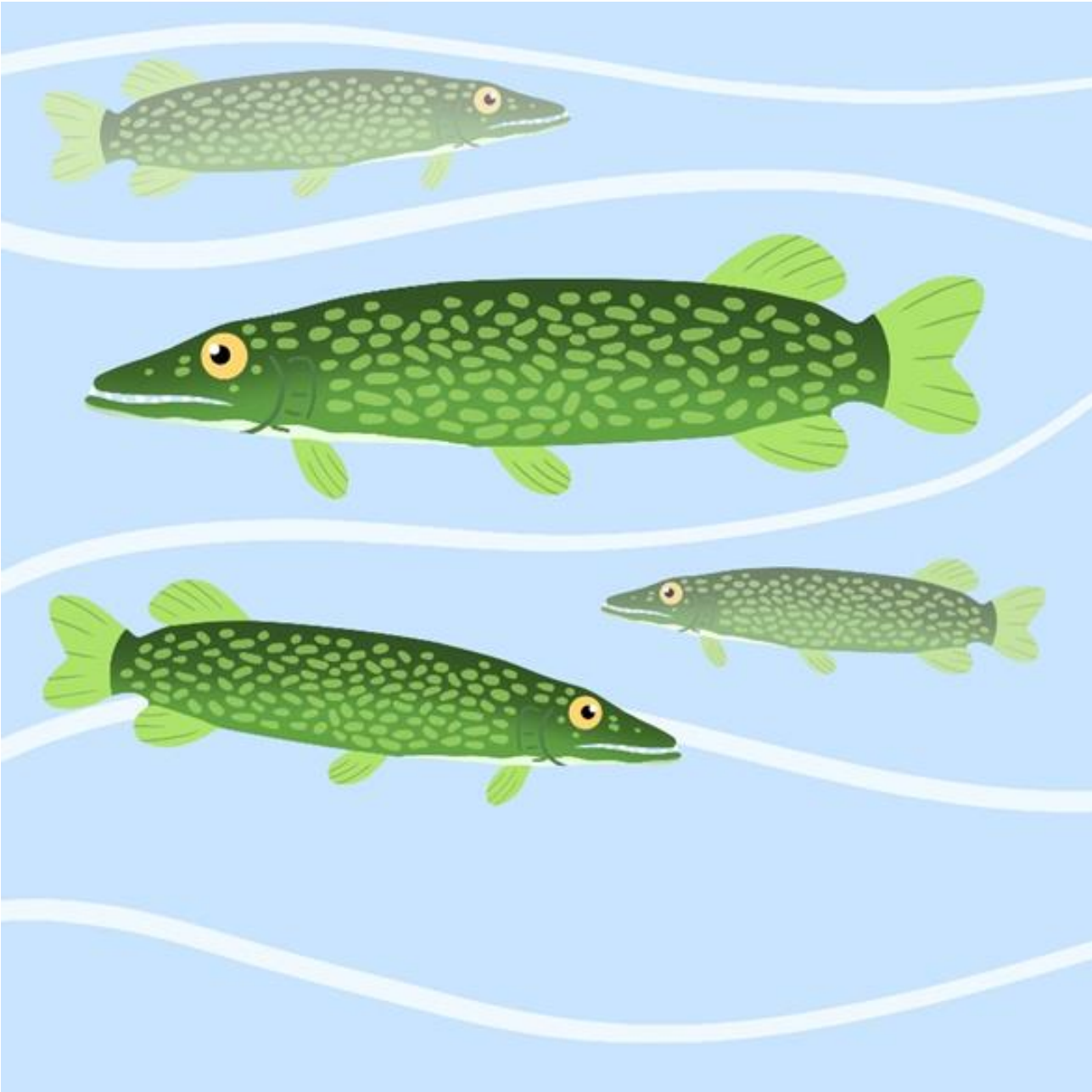

3

Aaniin minik mikinaak?

How many turtles?

Agindaasodaa!

Let’s count!

Niswi

Three

Bezhig mikinaak...niswi mikinaakwag

One turtle...three turtles

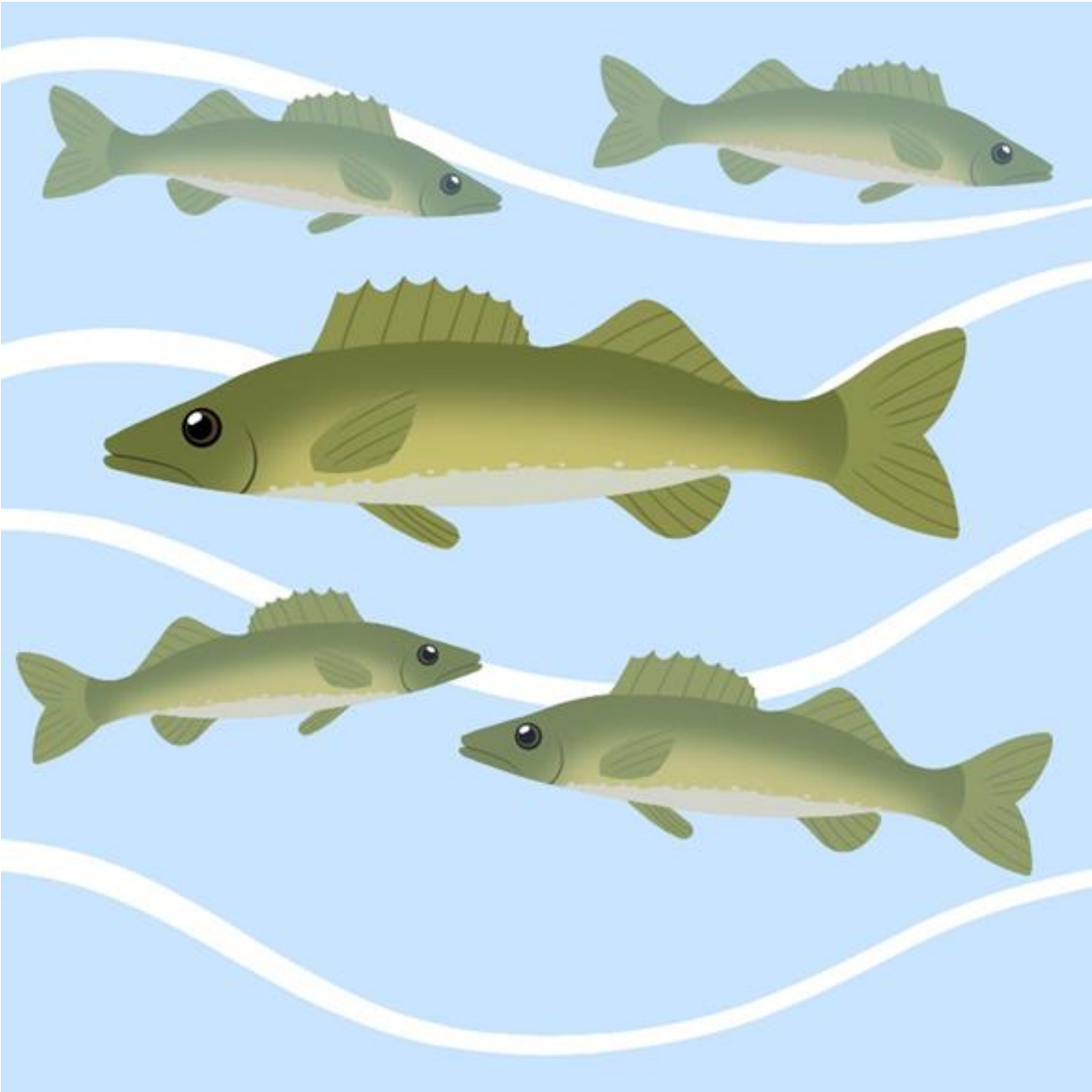

4

Aaniin minik ginoozheg?

How many northern pike?

Agindaasodaa!

Let's count!

Niiwin

Four

Bezhig ginoozhe...niiwin ginoozheg

One northern pike...niiwin northern pike

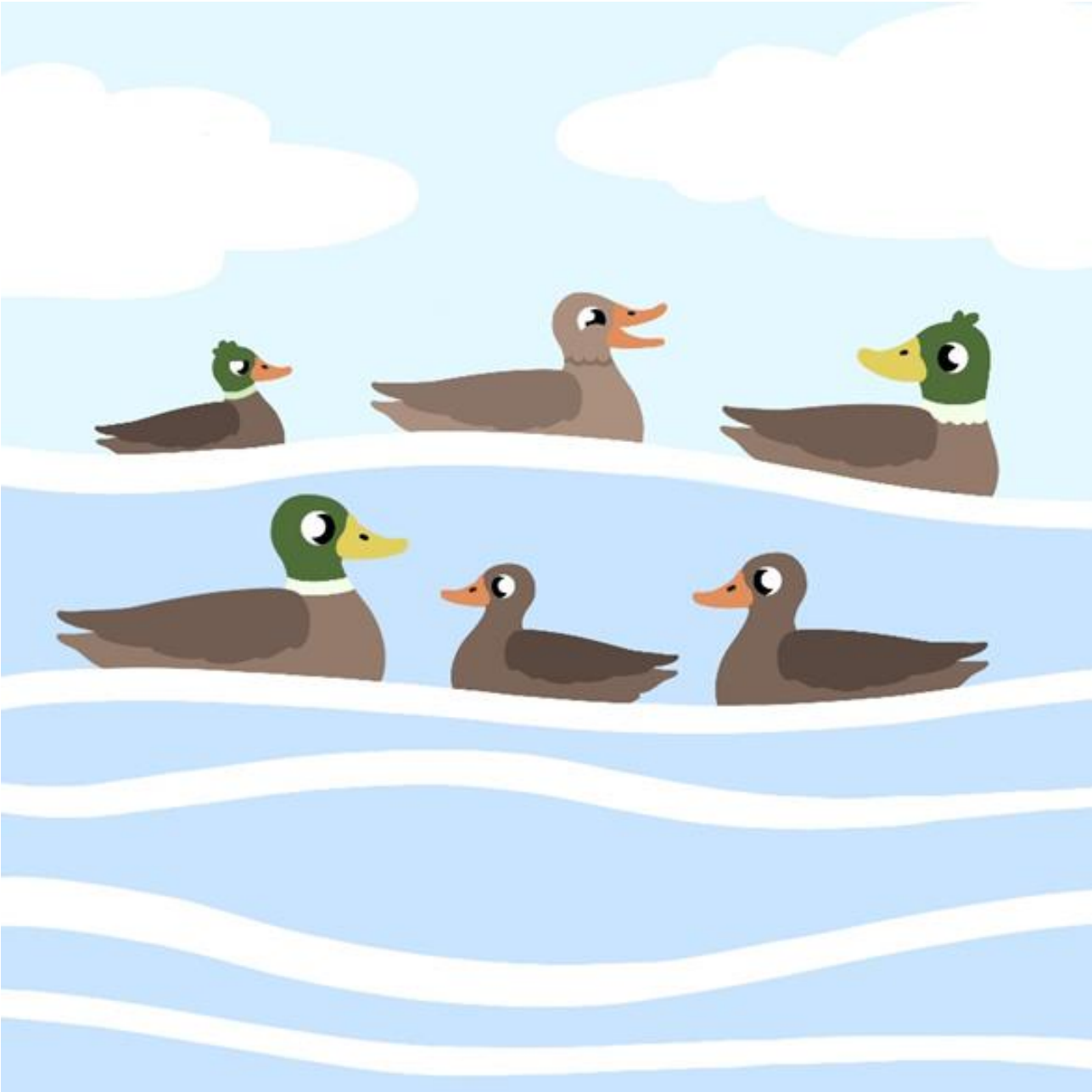

5

Aaniin minik ogaawag?

How many walleye?

Agindaasodaa!

Let's count!

Naanan

Five

Bezhig ogaa...naanan ogaawag

One walleye...five walleyes

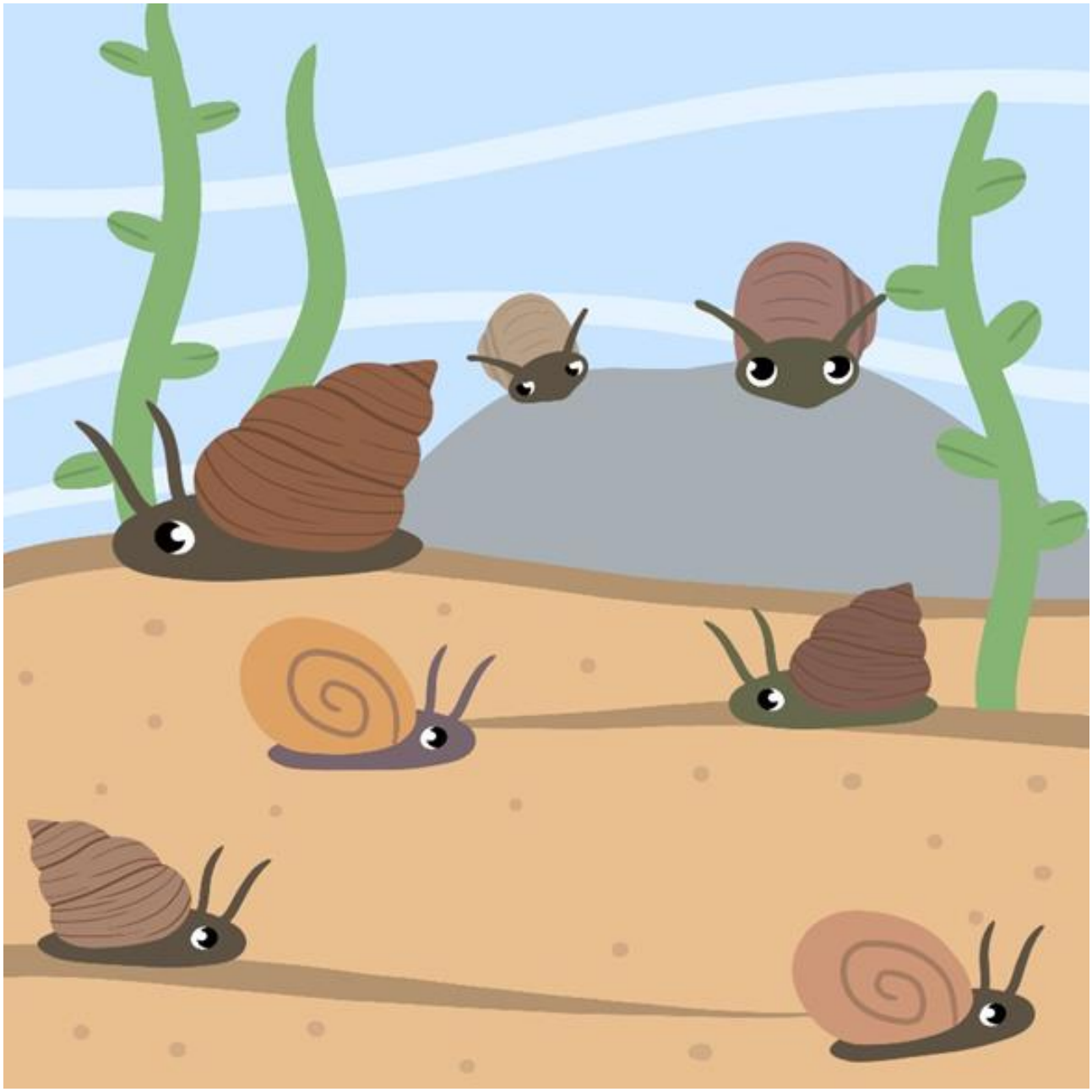

6

Aaniin minik zhiishiibag?

How many ducks?

Agindaasodaa!

Let's count!

Ningodwaaswi

Six

Bezhig zhiishiib...ningodwaaswi zhiishiibag

One duck...six ducks

7

Aaniin minik biimiskodisiig?

How many snails?

Agindaasodaa!

Let's count!

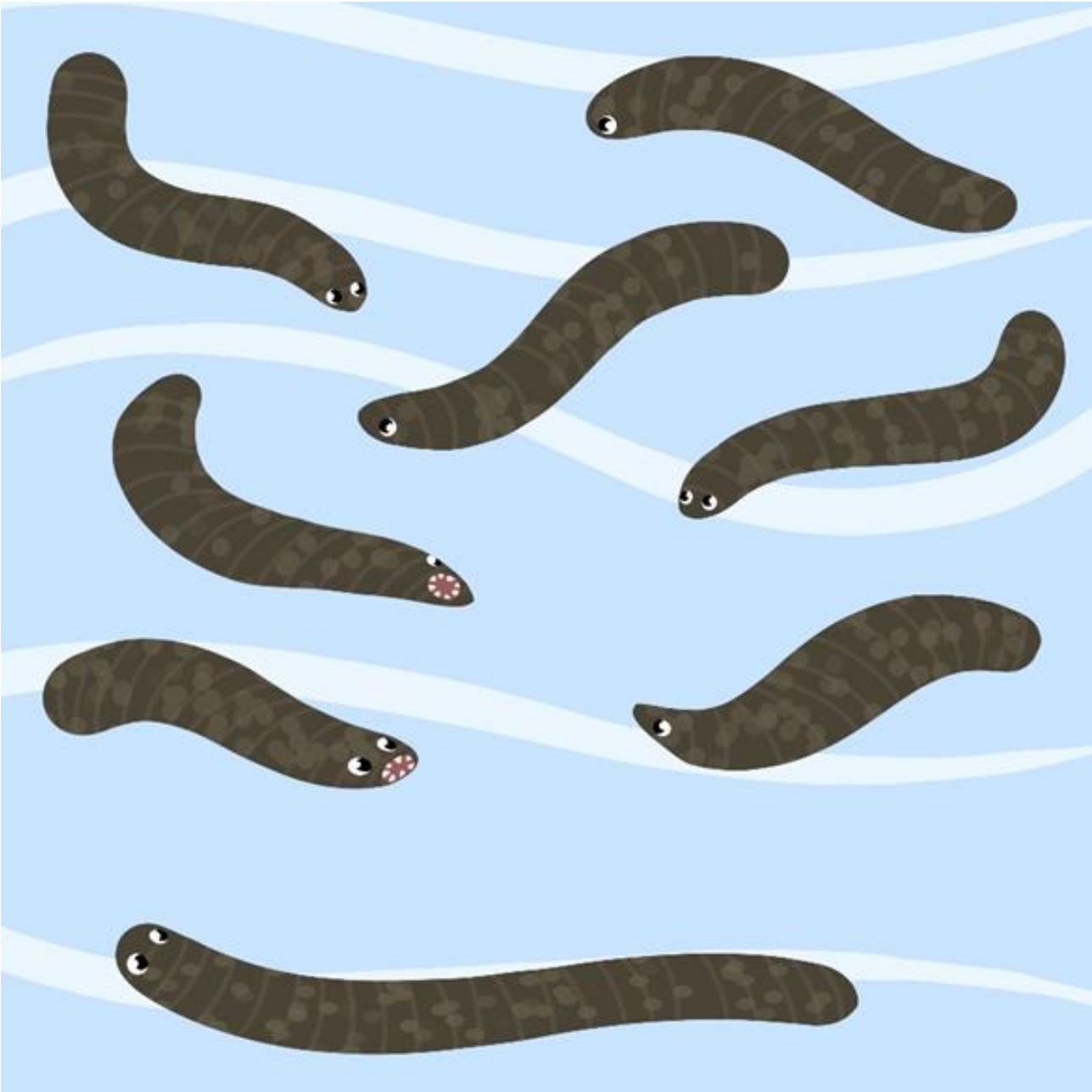

Niizhwaaswi

Seven

Bezhig biimiskodisii...
niizhwaaswi biimiskodisiig

One snail...seven snails

8

Aaniin minik zagaskwayag?

How many leeches?

Agindaasodaa!

Let's count!

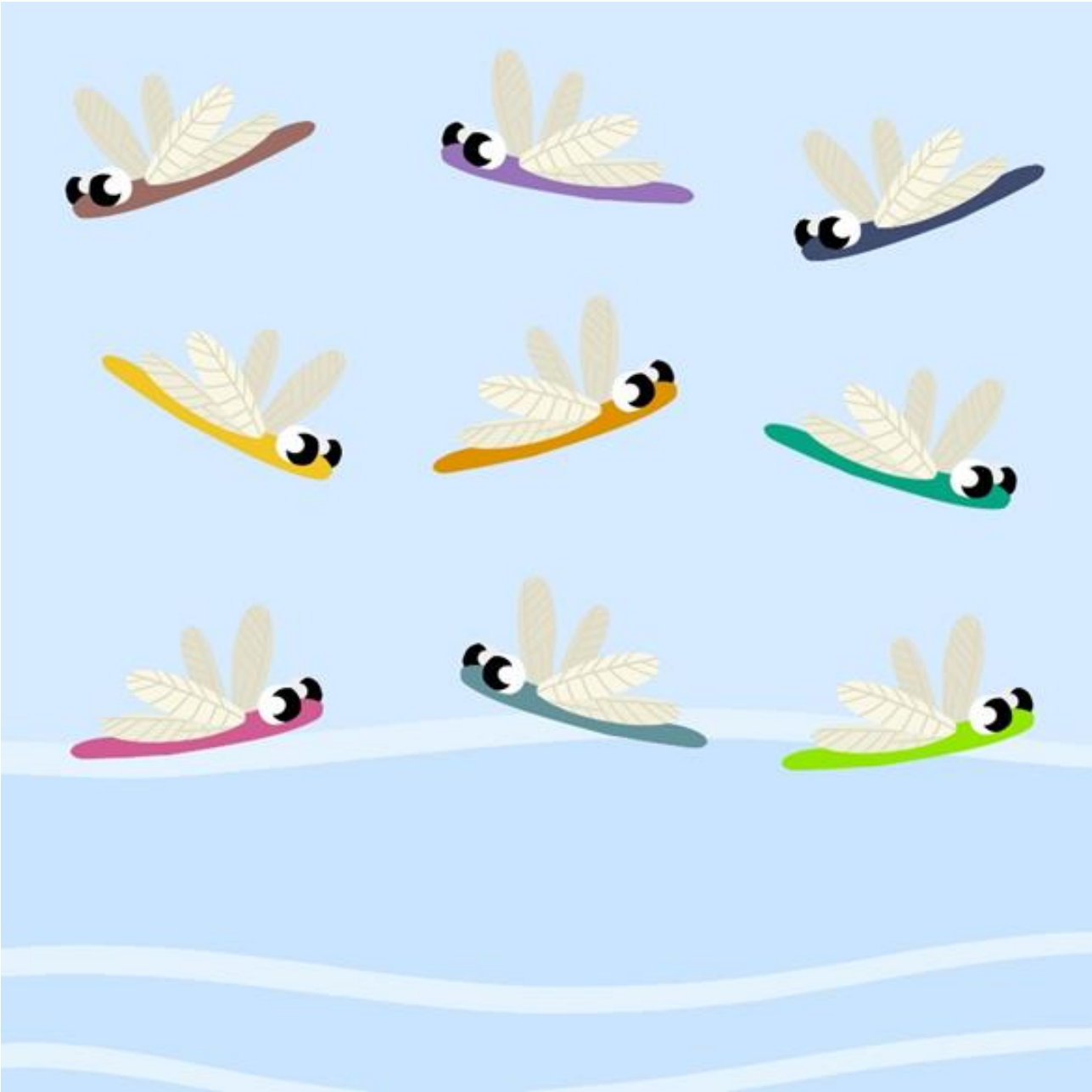

Nishwaaswi

Eight

Bezhig zagaskway... nishwaaswi zagaskwayag

One leech...eight leeches

9

Aaniin minik oboodashkwaanishiinhyag?

How many dragonflies?

Agindaasodaa!

Let's count!

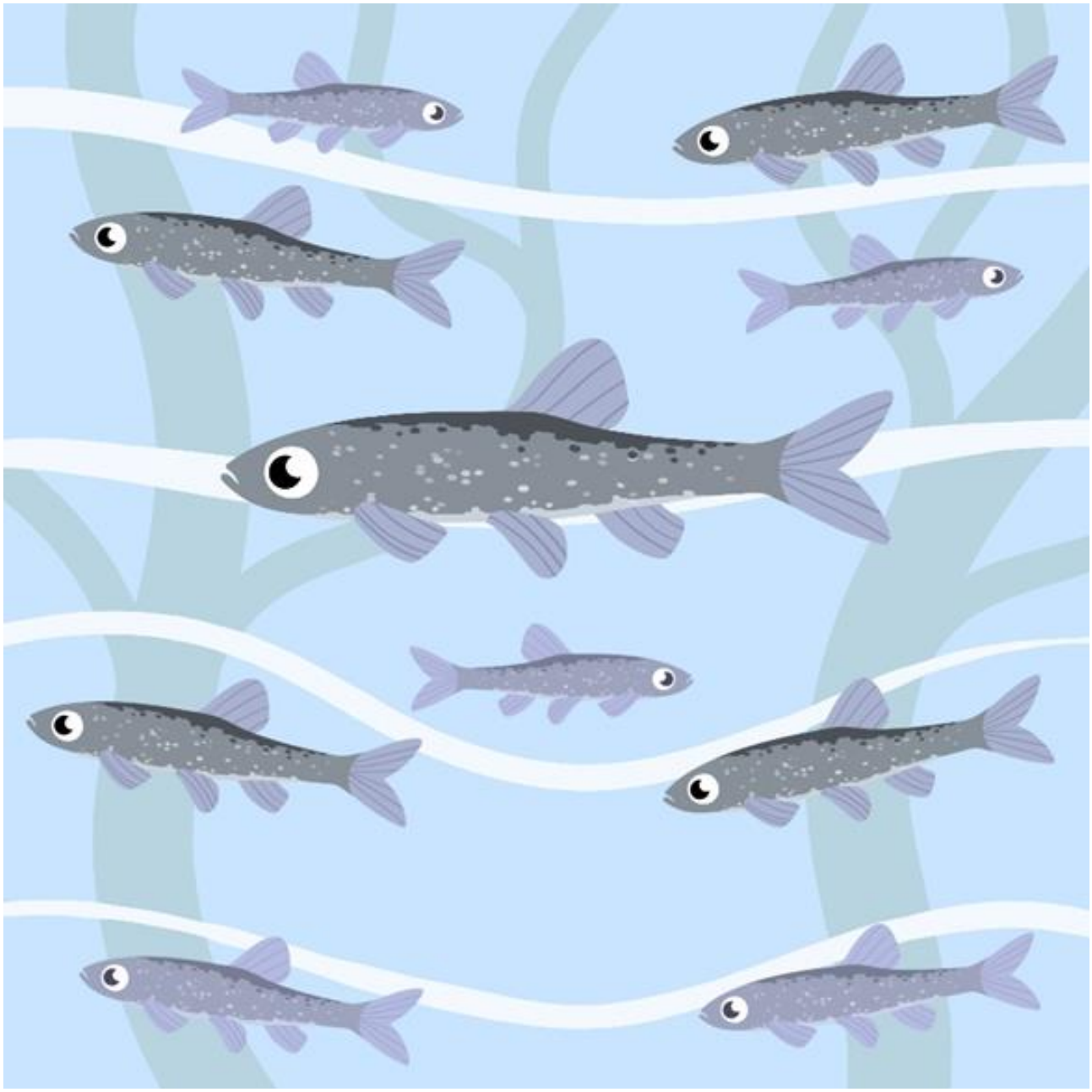

Zhaangaswi

Nine

bezhig oboodashkwaanishiinh…

one dragonfly…

zhaangaswi oboodashkwaanishiinhyag

nine dragonflies

10

Aaniin minik giigoozhensag?

How many minnows?

Agindaasodaa!

Let's count!

Midaaswi

Ten

bezhig giigoozhens…

one dragonfly…

midaaswi giigoozhensag

ten dragonflies